Counting in 3s

1. Count in 3s.

	6		12			21			30		

2.

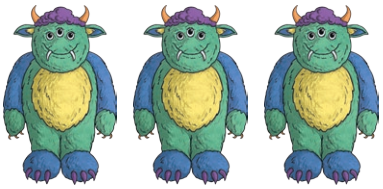

There are 3 eyes on each monster. How many eyes are on 3 monsters?

_____ eyes

3.

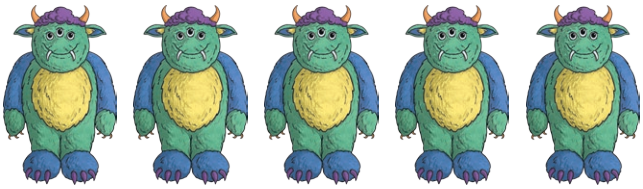

How many eyes are on 5 monsters?

_____ eyes

4.

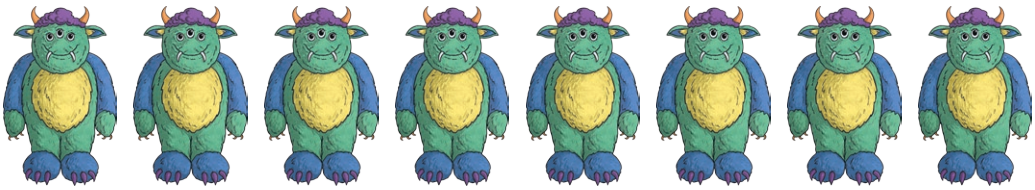

How many eyes are on 8 monsters?

_____ eyes

5.

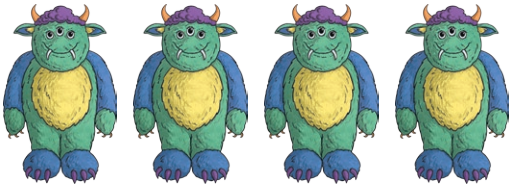

How many eyes are on 4 monsters?

_____ eyes

6.

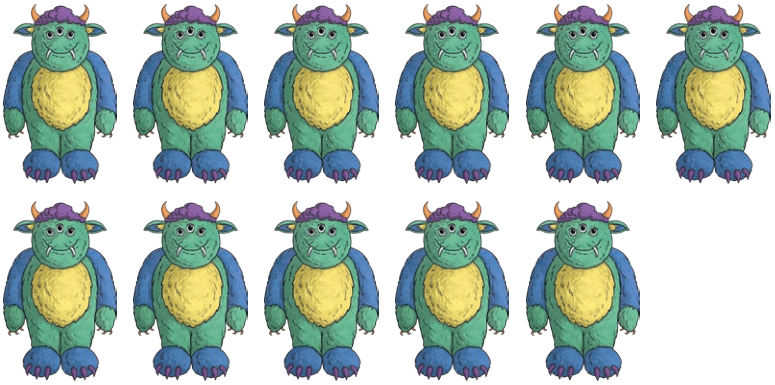

How many eyes are on 11 monsters?

_____ eyes

Counting in 3s **Answers**

1. Count in 3s.

3	6	**9**	12	**15**	**18**	21	**24**	**27**	30	**33**	**36**

2.

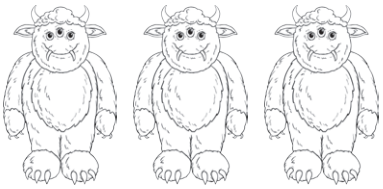

There are 3 eyes on each monster. How many eyes are on 3 monsters?

9 eyes

3.

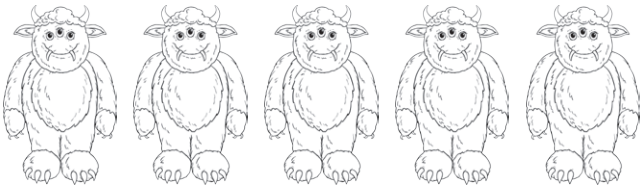

How many eyes are on 5 monsters?

15 eyes

4.

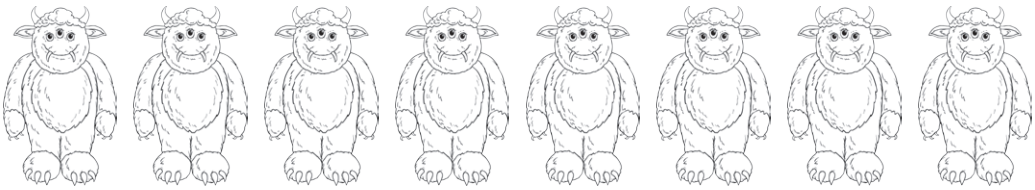

How many eyes are on 8 monsters?

24 eyes

5.

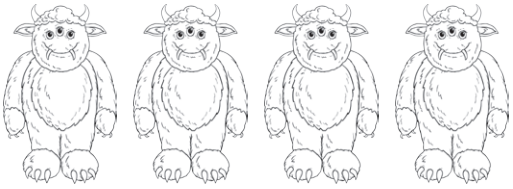

How many eyes are on 4 monsters?

12 eyes

6.

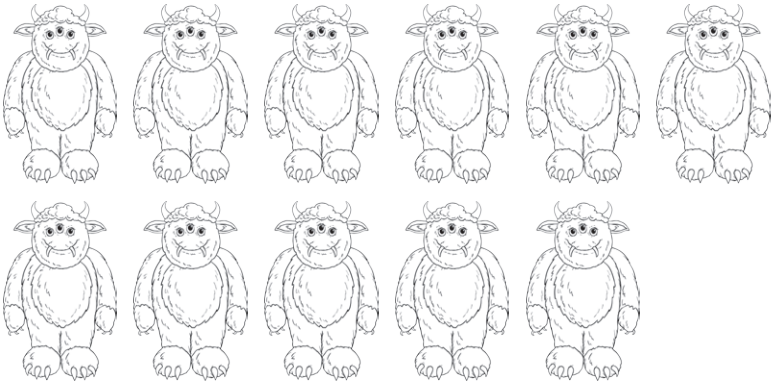

How many eyes are on 11 monsters?

33 eyes

Counting in 3s

1. Count in 3s.

2.

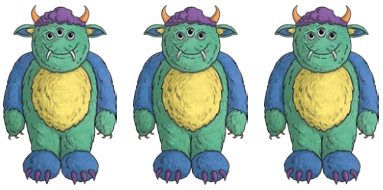

There are 3 eyes on each monster. How many eyes are on 3 monsters?

3 monsters have _____ eyes altogether.

3. How many eyes are on 5 monsters? Use the working out box to help you.
5 monsters have _____ eyes altogether.

4. How many eyes are on 8 monsters?
8 monsters have _____ eyes altogether.

5. How many eyes are on 4 monsters?
4 monsters have _____ eyes altogether.

visit twinkl.com

6. How many eyes are on 11 monsters?
   11 monsters have _____ eyes altogether.

Challenge

There are 12 eyes altogether. How many monsters are there?
You may use drawings to help you.

visit twinkl.com

Counting in 3s **Answers**

1. Count in 3s.

3	**6**	**9**	**12**	**15**	**18**	**21**	**24**	**27**	**30**	**33**	**36**

2.

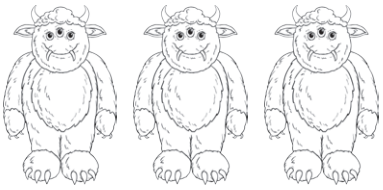

There are 3 eyes on each monster. How many eyes are on 3 monsters?

3 monsters have **9** eyes altogether.

3. How many eyes are on 5 monsters? Use the working out box to help you.
5 monsters have **15** eyes altogether.

4. How many eyes are on 8 monsters?
8 monsters have **24** eyes altogether.

5. How many eyes are on 4 monsters?
4 monsters have **12** eyes altogether.

6. How many eyes are on 11 monsters?
   11 monsters have **33** eyes altogether.

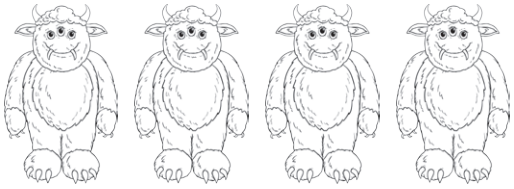

Challenge

There are 12 eyes altogether. How many monsters are there?
You may use drawings to help you.

4

Counting in 3s

1. Count in 3s.

2.

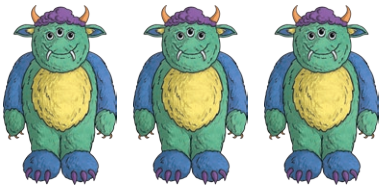

There are 3 eyes on each monster. How many eyes are on 3 monsters?

3 monsters have _____ eyes altogether.

3. How many eyes are on 8 monsters? Use the working out box to help you.
8 monsters have _____ eyes altogether.

4. How many eyes are on 9 monsters?
9 monsters have _____ eyes altogether.

5. How many eyes are on 7 monsters?
7 monsters have _____ eyes altogether.

visit twinkl.com

6. If there are 12 eyes, how many monsters are there?
   There are _____ monsters.

7. If there are 33 eyes, how many monsters are there?
   There are _____ monsters.

Challenge

If there are 24 monster eyes, how many arrays can you make?

visit twinkl.com

Counting in 3s **Answers**

1. Count in 3s.

3	**6**	**9**	**12**	**15**	**18**	**21**	**24**	**27**	**30**	**33**	**36**

2.

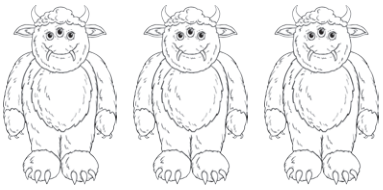

There are 3 eyes on each monster. How many eyes are on 3 monsters?

3 monsters have **9** eyes altogether.

3. How many eyes are on 8 monsters? Use the working out box to help you.
8 monsters have **24** eyes altogether.

4. How many eyes are on 9 monsters?
9 monsters have **27** eyes altogether.

5. How many eyes are on 7 monsters?
7 monsters have **21** eyes altogether.

1. If there are 12 eyes, how many monsters are there?
   There are 4 monsters.

2. If there are 33 eyes, how many monsters are there?
   There are 11 monsters.

Challenge

If there are 24 monster eyes, how many arrays can you make?

1× 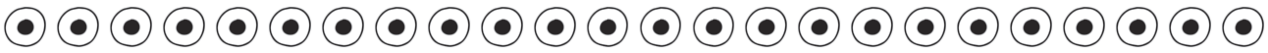

24