Counting in 4s

1. Count in 4s.

	8		**16**				**32**				**48**

2.

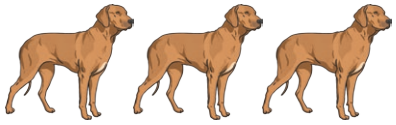

There are 4 legs on each dog. How many legs are on 3 dogs?

_____ legs

3.

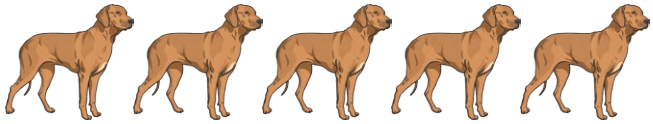

How many legs are on 5 dogs?

_____ legs

4.

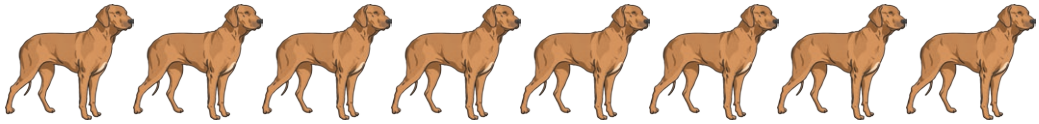

How many legs are on 8 dogs?

_____ legs

5.

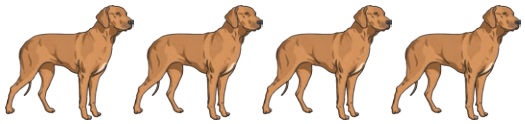

How many legs are on 4 dogs?

_____ legs

6.

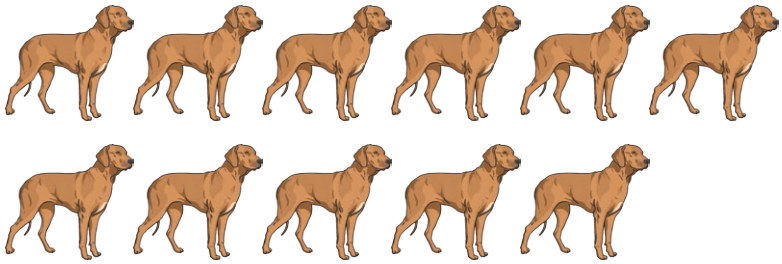

How many legs are on 11 dogs?

_____ legs

Counting in 4s **Answers**

1. Count in 4s.

4	8	**12**	16	**20**	**24**	**28**	32	**36**	**40**	**44**	48

2.

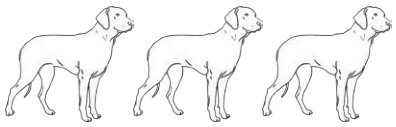

There are 4 legs on each dog. How many legs are on 3 dogs?

12 legs

3.

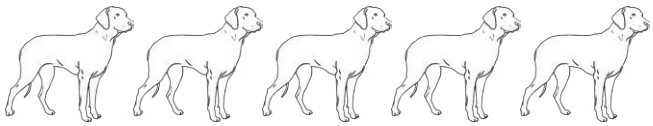

How many legs are on 5 dogs?

20 legs

4.

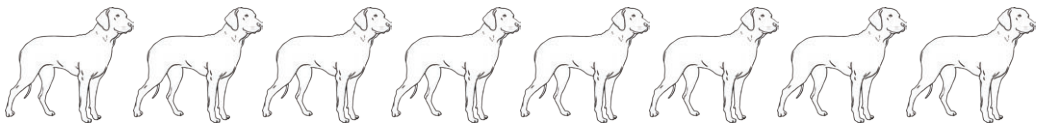

How many legs are on 8 dogs?

32 legs

5.

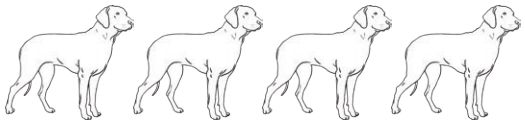

How many legs are on 4 dogs?

16 legs

6.

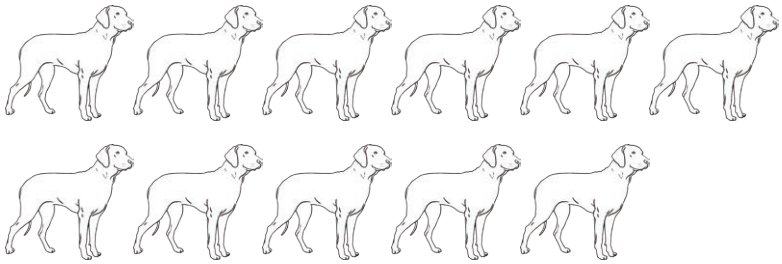

How many legs are on 11 dogs?

44 legs

Counting in 4s

1. Count in 4s.

2.

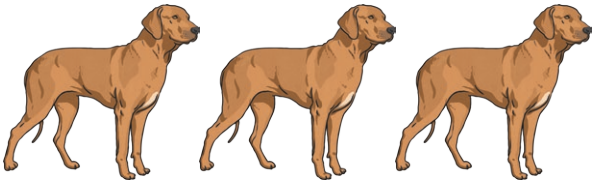

There are 4 legs on each dog. How many legs are on 3 dogs?
   3 dogs have _____ legs altogether.

3. How many legs are on 5 dogs? Use the working out box to help you.
   5 dogs have _____ legs altogether.

4. How many legs are on 8 dogs?
   8 dogs have _____ legs altogether.

5. How many legs are on 4 dogs?
   4 dogs have _____ legs altogether.

visit twinkl.com

6. How many legs are on 11 dogs?
   11 dogs have _____ legs altogether.

Challenge

There are 36 legs altogether. How many dogs are there?
You may use drawings to help you.

visit twinkl.com

Counting in 4s **Answers**

1. Count in 4s.

4	**8**	**12**	**16**	**20**	**24**	**28**	**32**	**36**	**40**	**44**	**48**

2.

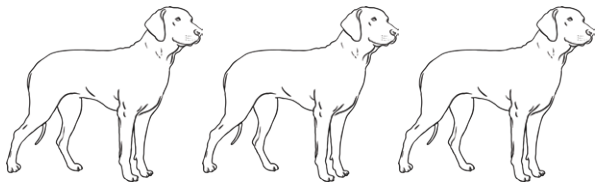

There are 4 legs on each dog. How many legs are on 3 dogs?
   3 dogs have 12 legs altogether.

3. How many legs are on 5 dogs? Use the working out box to help you.
   5 dogs have 20 legs altogether.

4. How many legs are on 8 dogs?
   8 dogs have 32 legs altogether.

5. How many legs are on 4 dogs?
   4 dogs have 16 legs altogether.

6. How many legs are on 11 dogs?
   11 dogs have 44 legs altogether.

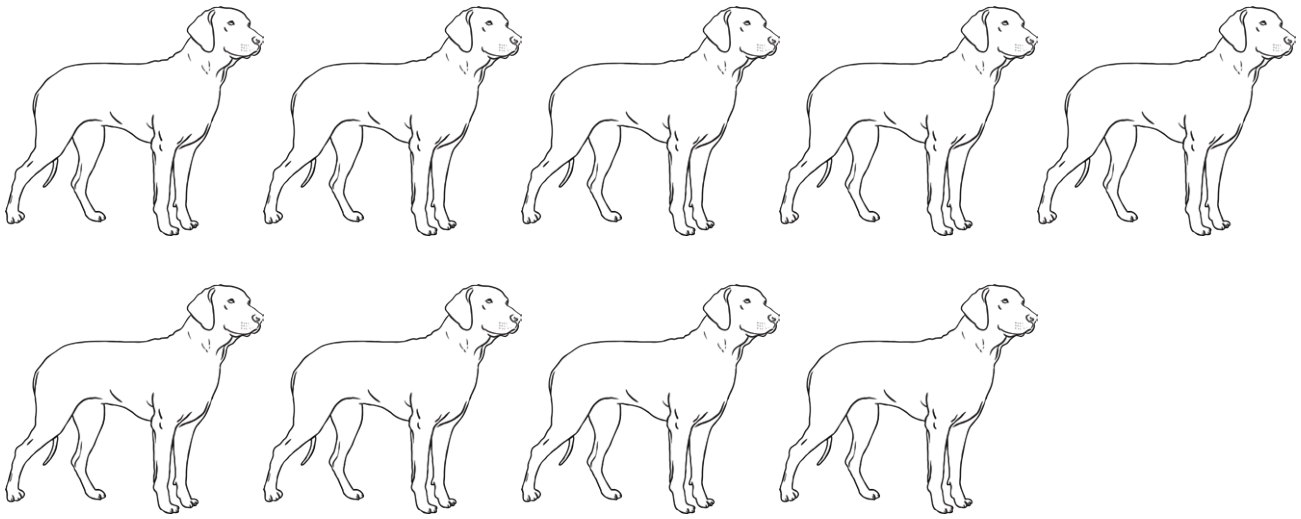

Challenge

There are 36 legs altogether. How many dogs are there?
You may use drawings to help you.

9 dogs

Counting in 4s

1. Count in 4s.

2.

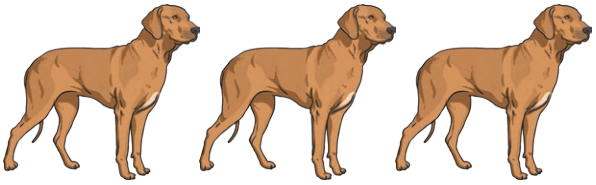

There are 4 legs on each dog. How many legs are on 3 dogs?
   3 dogs have _____ legs altogether.

3. How many legs are on 9 dogs? Draw the dogs below.
   9 dogs have _____ legs altogether.

4. How many legs are on 8 dogs?
   8 dogs have _____ legs altogether.

5. How many legs are on 7 dogs?
   7 dogs have _____ legs altogether.

visit twinkl.com

6. If there are 16 legs, how many dogs are there?
   There are _____ dogs.

7. If there are 44 legs, how many dogs are there?
   There are _____ dogs.

Challenge

If there are 32 dogs' legs, how many arrays can you make?

visit twinkl.com

Counting in 4s **Answers**

1. Count in 4s.

4	**8**	**12**	**16**	**20**	**24**	**28**	**32**	**36**	**40**	**44**	**48**

2.

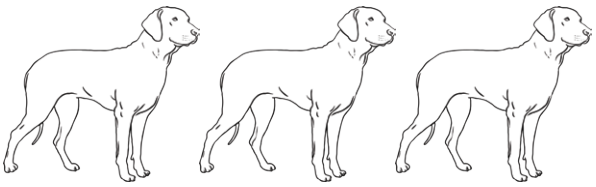

There are 4 legs on each dog. How many legs are on 3 dogs?
   3 dogs have **12** legs altogether.

3. How many legs are on 9 dogs? Draw the dogs below.
   9 dogs have **45** legs altogether.

4. How many legs are on 8 dogs?
   8 dogs have **32** legs altogether.

5. How many legs are on 7 dogs?
   7 dogs have **28** legs altogether.

6. If there are 16 legs, how many dogs are there?
   There are 4 dogs.

7. If there are 44 legs, how many dogs are there?
   There are 11 dogs. If there are 16 legs, how many dogs are there?

Challenge

If there are 32 dogs' legs, how many arrays can you make?

1× 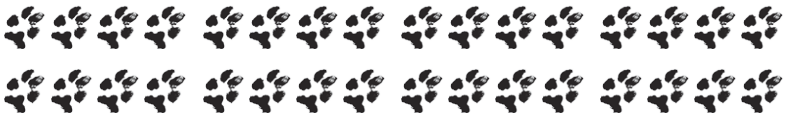

32

1× 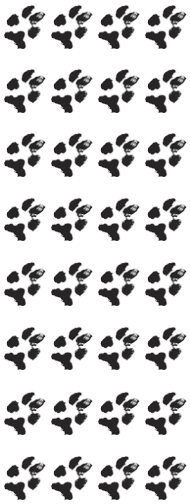

32